Midpoint Quadrilateral

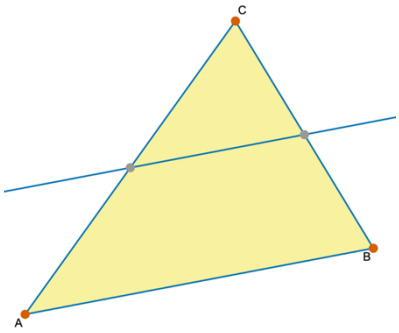

1. Why is a line through die midpoints of two sides of a triangle parallel to the third side of the triangle?

   Find an explanation.

2. Draw the midpoint quadrilateral of a square. Compare the areas of the square and the midpoint quadrilateral.

BY-SA

3.

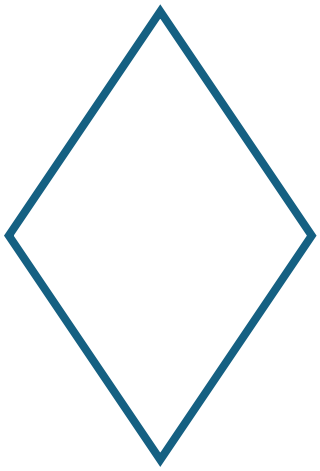

The rhombus below is the midpoint quadrilateral of quadrilateral $ABCD$.

   Construct the original quadrilateral $ABCD$.

4.

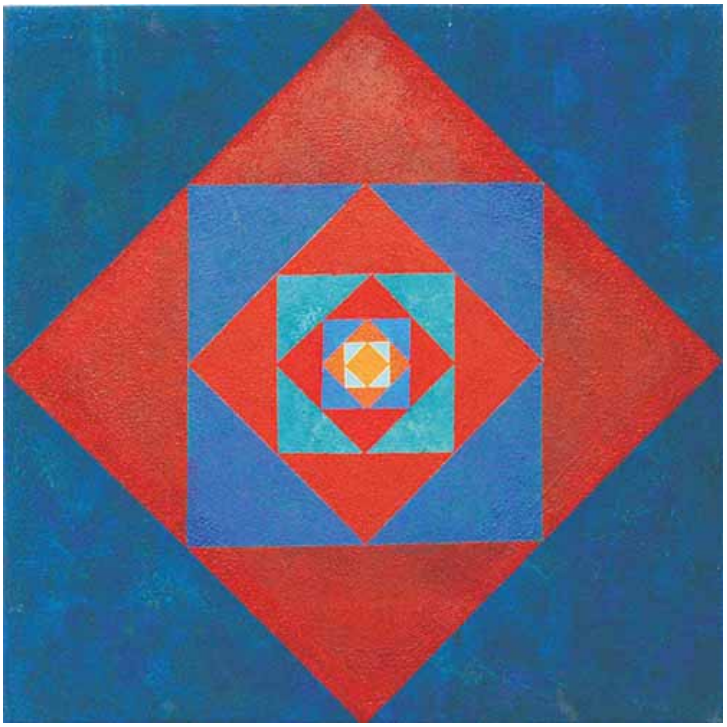

The Swiss artist Eugen Jost created the following painting.

   - Describe the structure of the painting.
   - Compare the areas of the midpoint quadrilaterals beginning with the outer square.

BY-SA